Math in Focus

SCHOOL to HOME Connections

Chapter 8 Numbers to 100

Dear Family,

In this chapter, your child will learn that counting by 2s or 5s is a faster way of counting a big number of objects.
Some of the skills your child will practice are:

- using pairs for counting
- counting by 5s up to 20 objects

Vocabulary to Practice

A **pair** is a set of two objects that are either used together or regarded as a unit, such as a pair of socks, a pair of spectacles, and so on.

2s are a group of 2 people or objects.

5s are a group of 5 people or objects.

Activity Shoes Galore

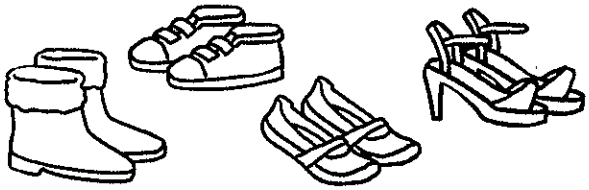

Learning to count in pairs or by 2s, and later by 5s, is a skill that will enable your child to count many objects in a shorter amount of time. It is also a skill which will later help them to master multiplication facts.

You will need up to 10 pairs of shoes.

- Assemble a collection of shoes with your child's help. Once all the shoes have been laid out, ask your child to count the shoes in pairs.
- Ask your child to then count the shoes by 5s.

© 2012 Marshall Cavendish International (Singapore) Private Limited. Copying is permitted; see page ii.

Name: _____

CHAPTER 8 Numbers to 100

Lesson 1 Counting by 2s

Match. Count by 2s and write.

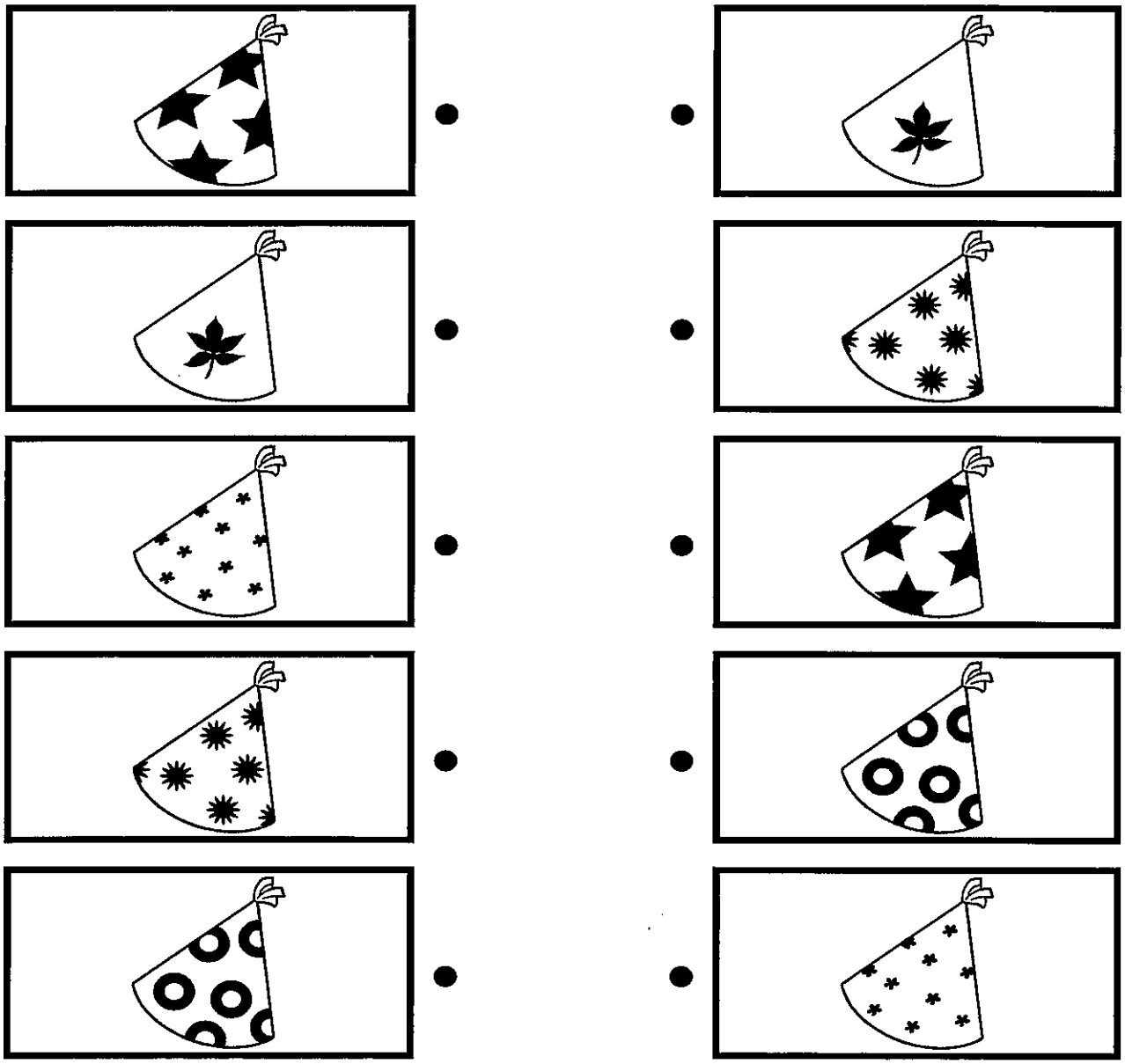

How many in all? _____

© 2012 Marshall Cavendish International (Singapore) Private Limited. Copying is permitted; see page ii.

Name: _____

Count and write.

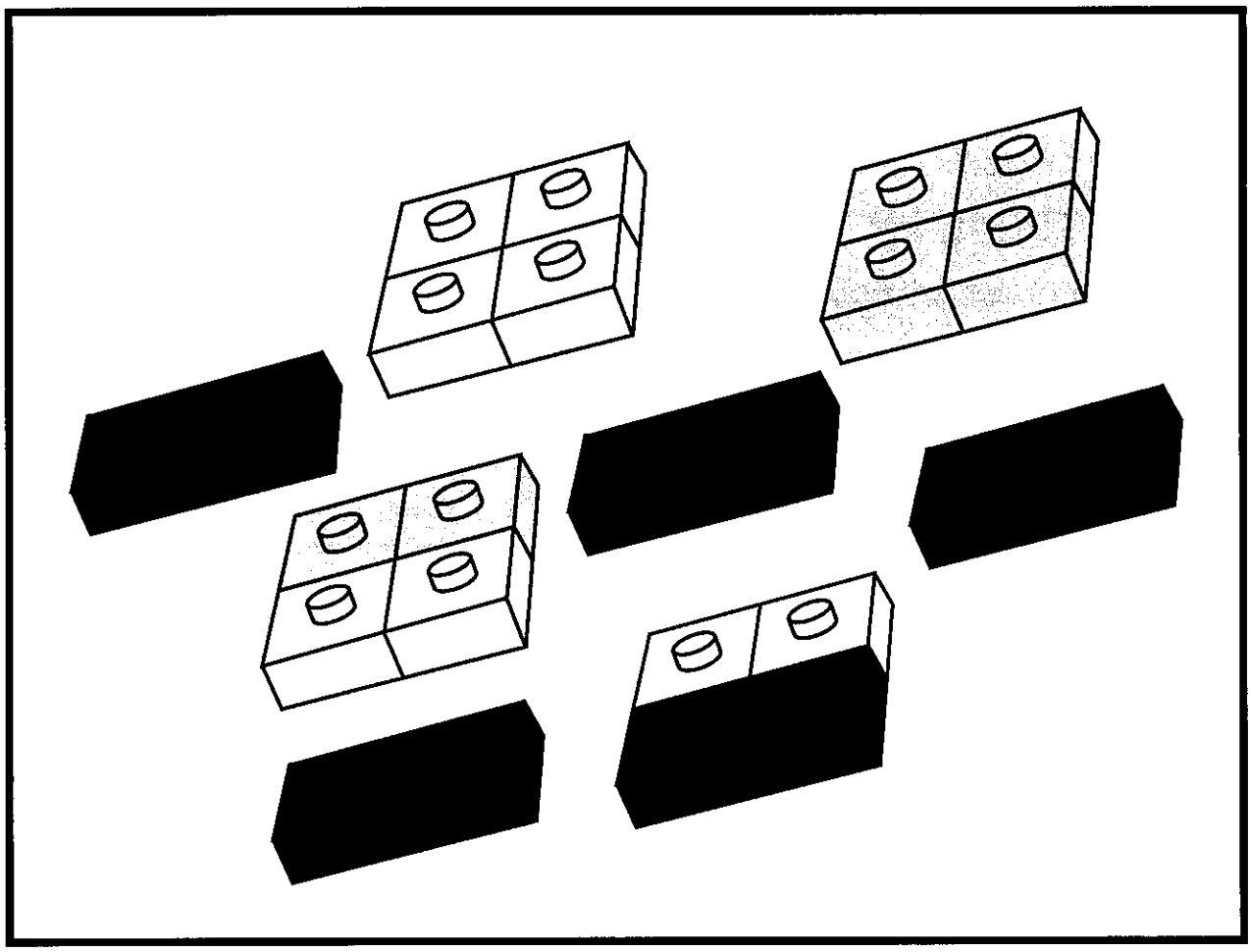

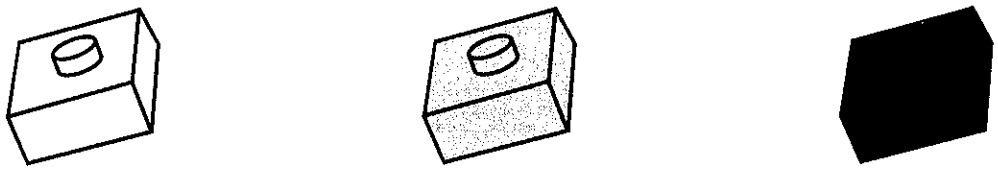

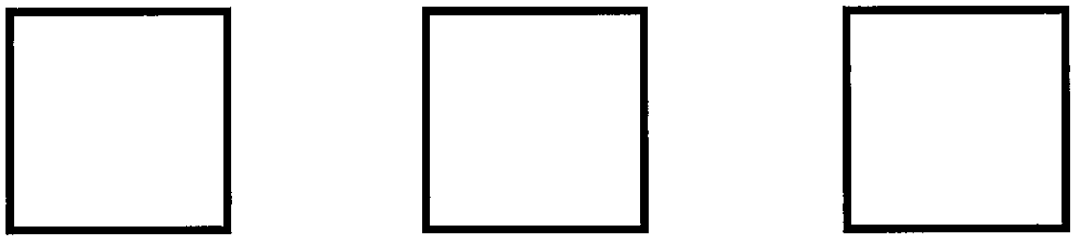

© 2012 Marshall Cavendish International (Singapore) Private Limited. Copying is permitted; see page ii.

Name: _____

Lesson 2 Counting by 5s

Count by 2s or count by 5s? Put a ✔.

1

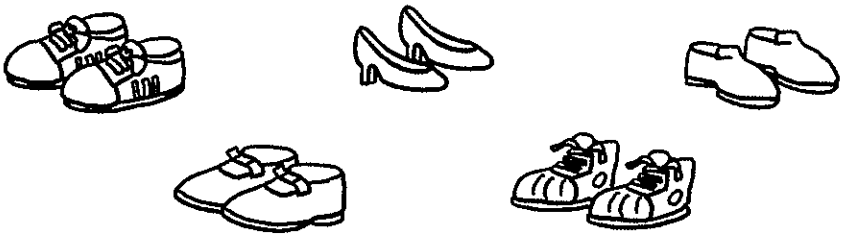

2s	
5s	

2

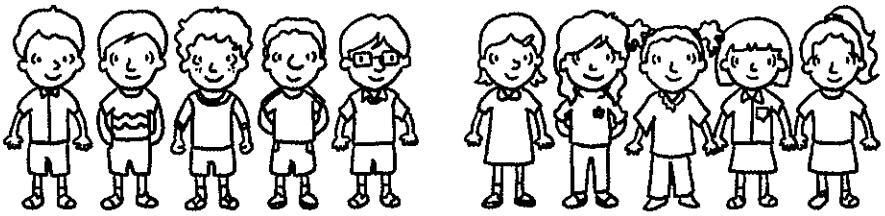

2s	
5s	

3

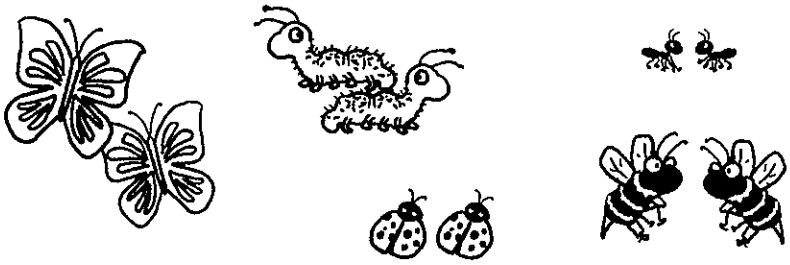

2s	
5s	

© 2012 Marshall Cavendish International (Singapore) Private Limited. Copying is permitted; see page ii.

Name: _____

Circle the groups of 5 apples.

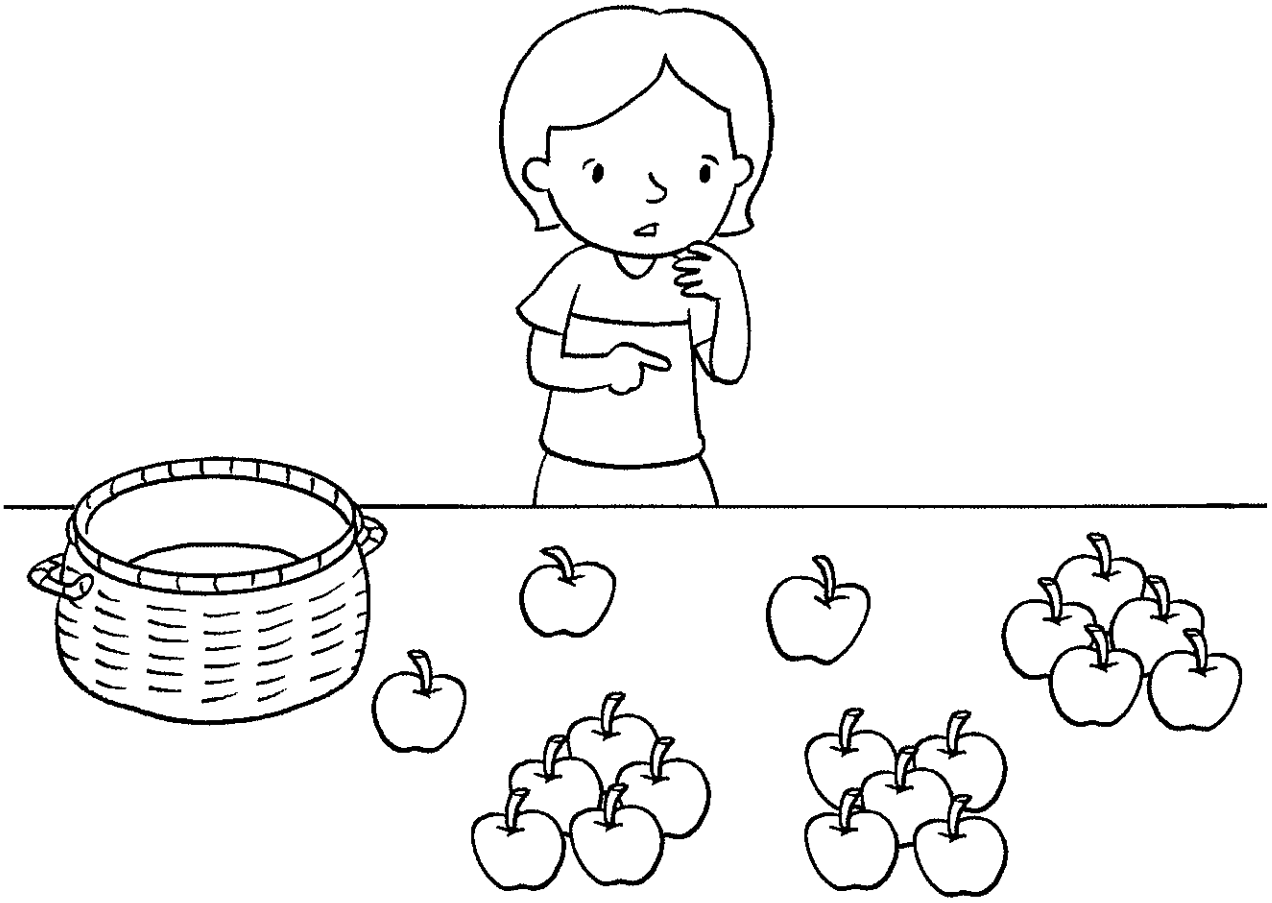

Make the tally.

© 2012 Marshall Cavendish International (Singapore) Private Limited. Copying is permitted; see page ii.

Name: _____

Lesson 3 Counting by 10s to 100

Circle 70.

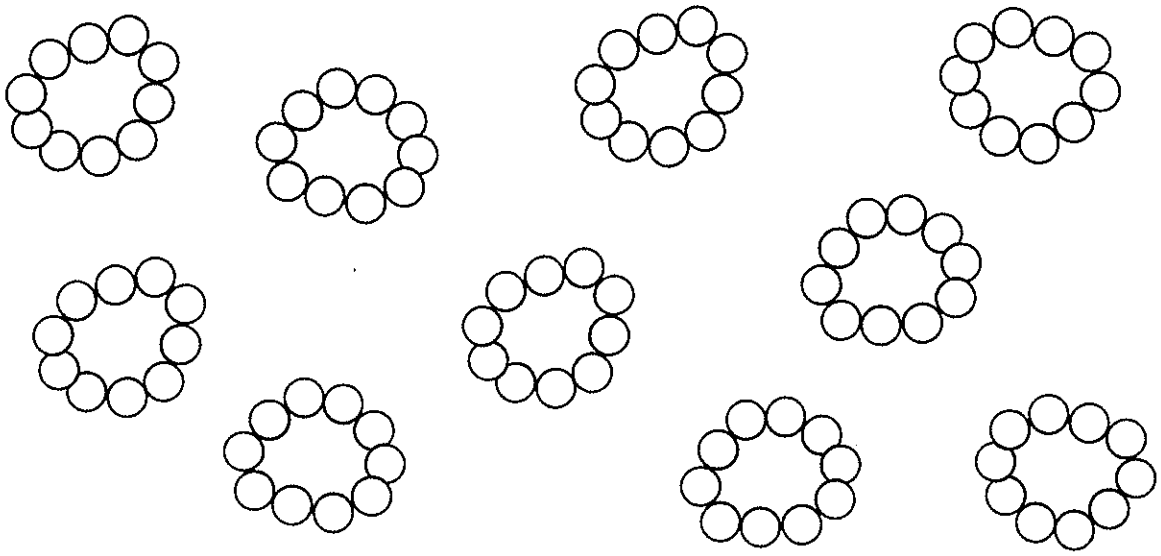

Circle 50.

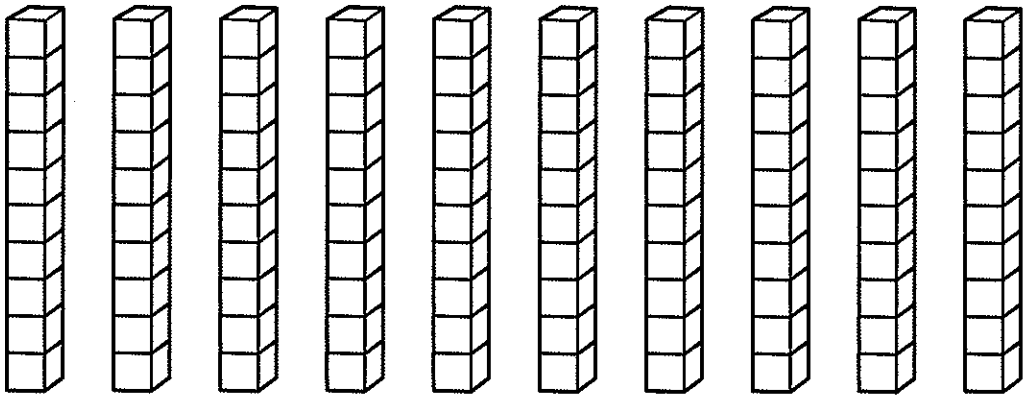

© 2012 Marshall Cavendish International (Singapore) Private Limited. Copying is permitted; see page ii.

Name: _____

Circle groups of 10. Then, count and circle.

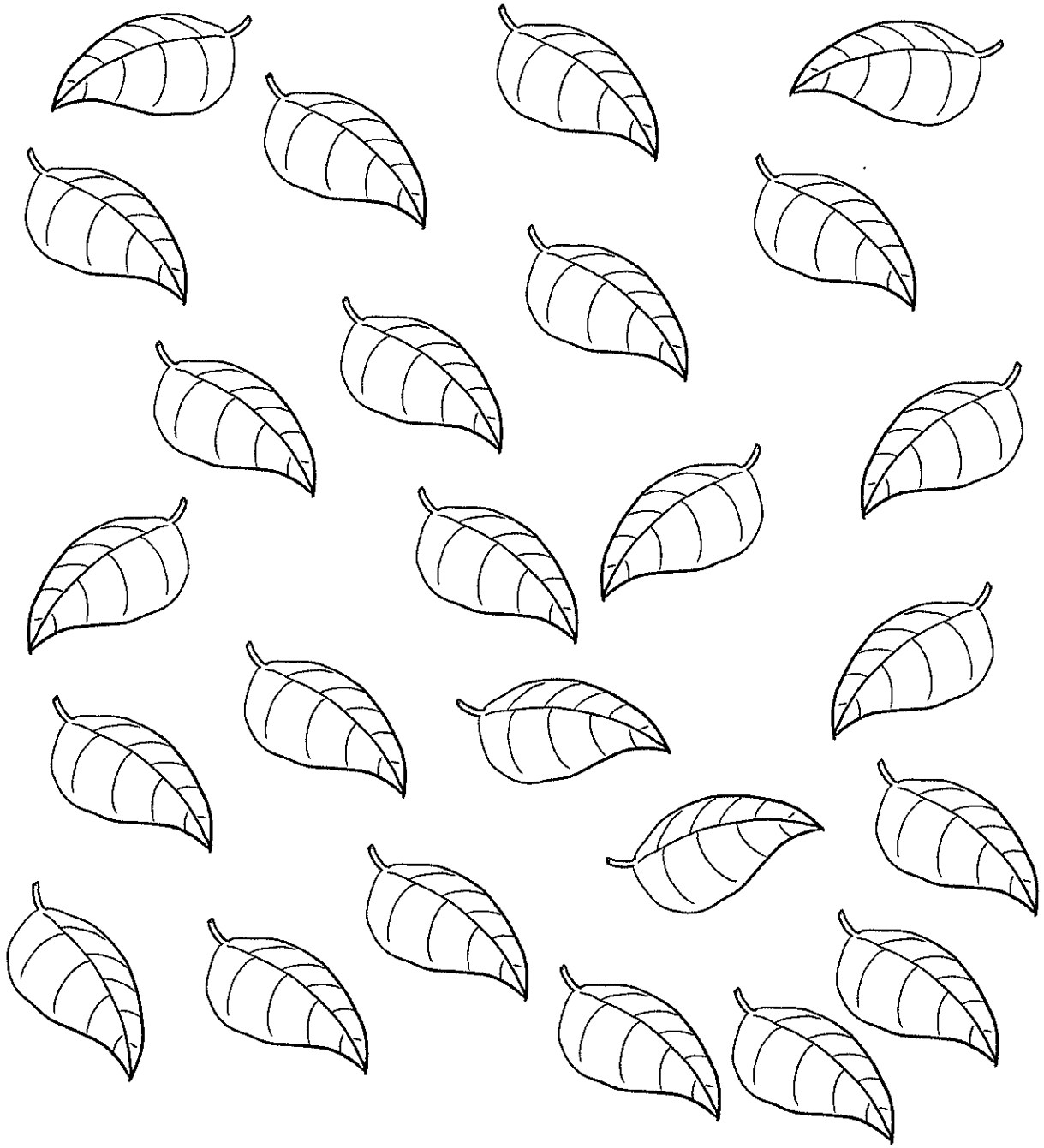

How many in all? 15 22 25 28

© 2012 Marshall Cavendish International (Singapore) Private Limited. Copying is permitted; see page ii.

Name: _____

Lesson 4 Numbers 20 to 49

Color.

1

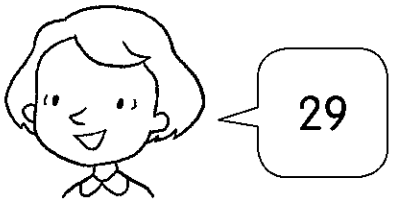

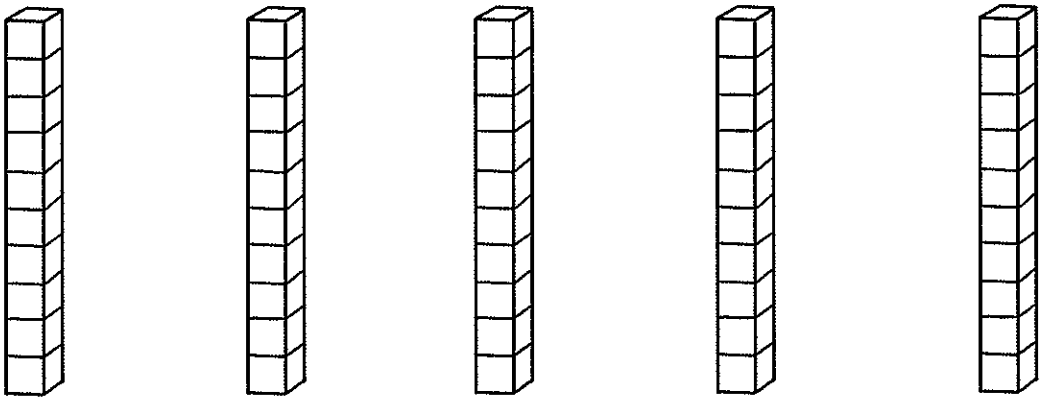

2

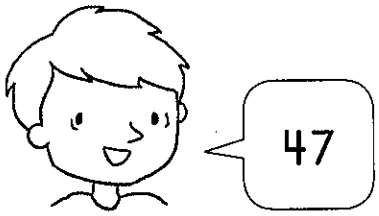

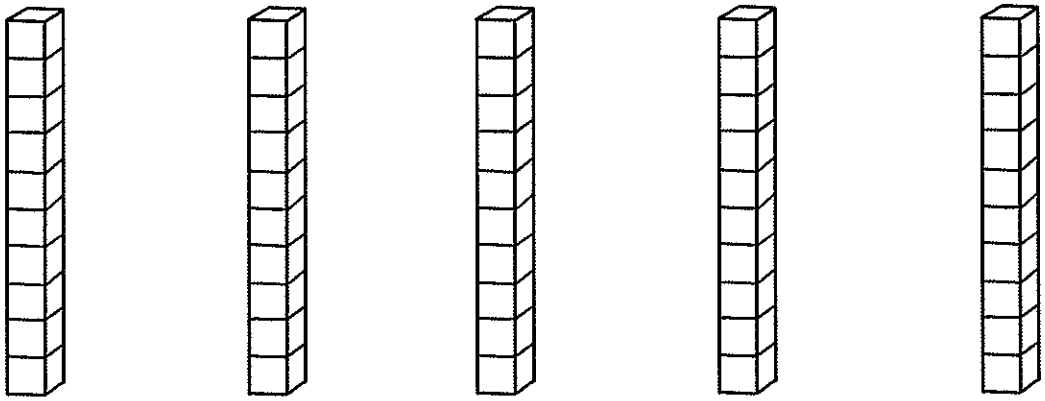

© 2012 Marshall Cavendish International (Singapore) Private Limited. Copying is permitted; see page ii.

Name: _____

What comes next? Put a ✔.

1

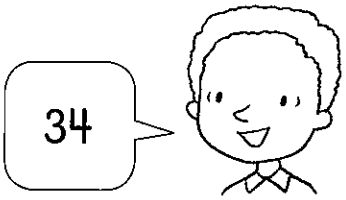

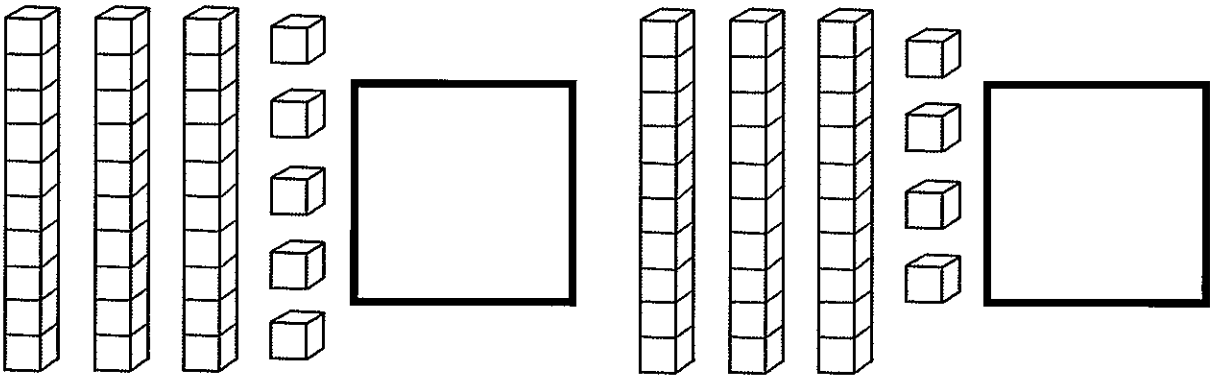

2

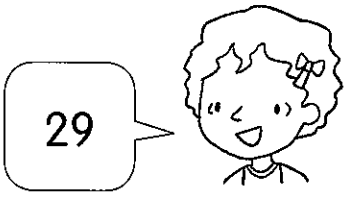

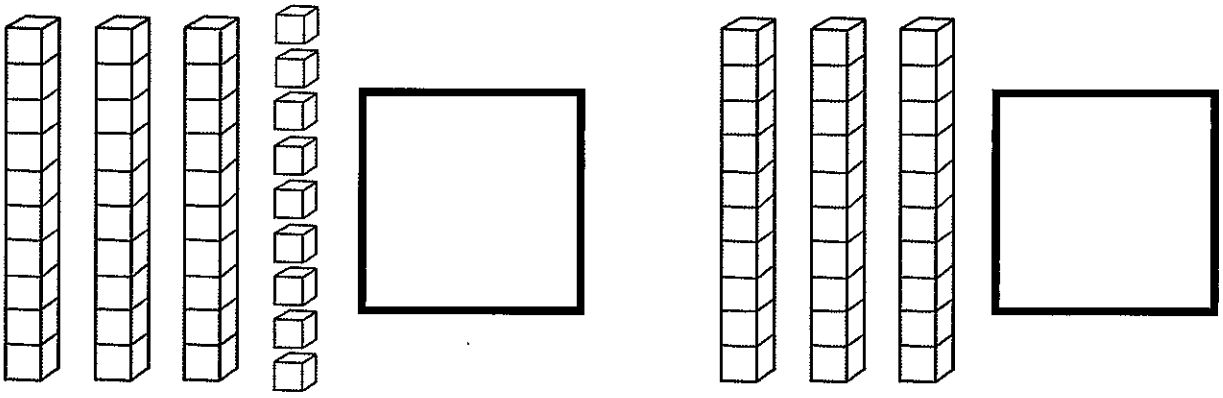

© 2012 Marshall Cavendish International (Singapore) Private Limited. Copying is permitted; see page ii.

Name: _____

Color the missing number.

1. 22, 23, [24 / 34 / 42], 25, 26

2. 29, [20 / 38 / 30], 31, 32, 33

3. 45, 46, 47, 48, [44 / 49 / 50]

4. 33, 34, 35, [32 / 36 / 38], 37

5. [13 / 29 / 30], 31, 32, 33, 34

© 2012 Marshall Cavendish International (Singapore) Private Limited. Copying is permitted; see page ii.

Name: _____

Lesson 5 Numbers 50 to 79

Color.

1

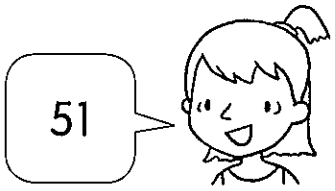

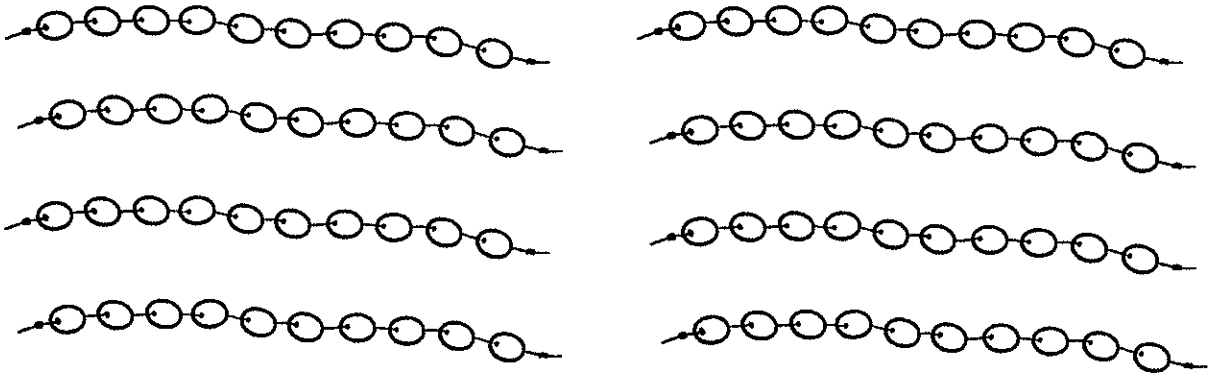

2

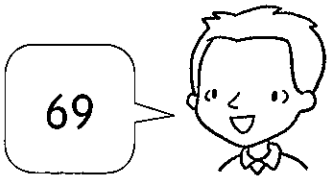

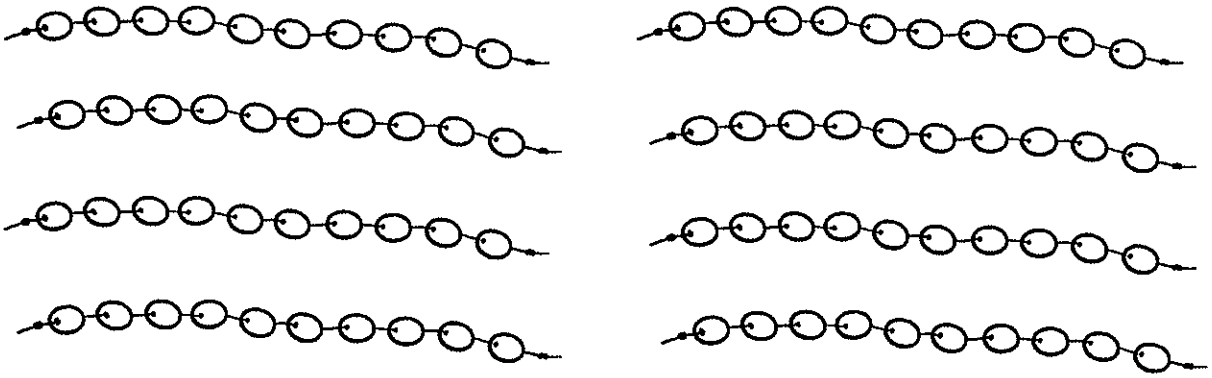

© 2012 Marshall Cavendish International (Singapore) Private Limited. Copying is permitted; see page ii.

Name: _____

What comes before? Put a ✔.

1

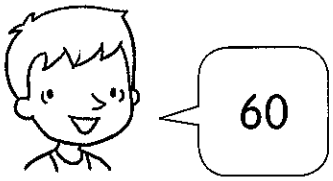

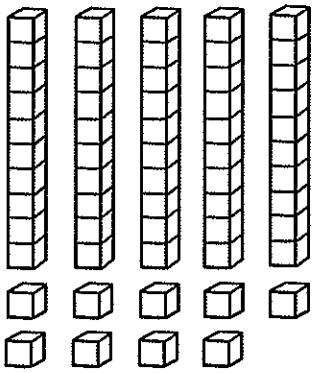

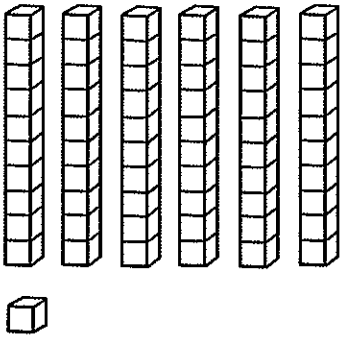

2

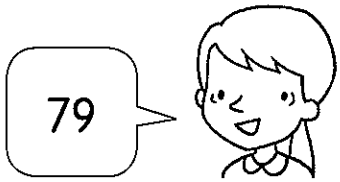

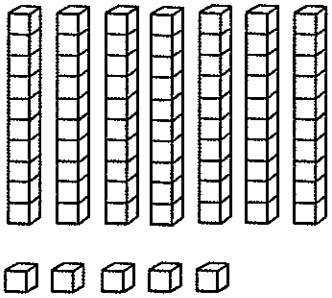

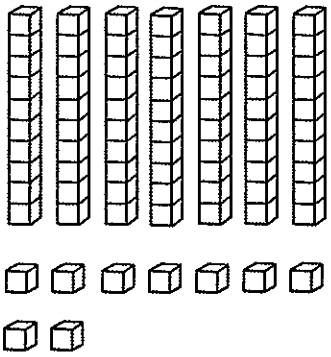

© 2012 Marshall Cavendish International (Singapore) Private Limited. Copying is permitted; see page ii.

Name: _____

Which is the missing number? Color.

1

52	53	54	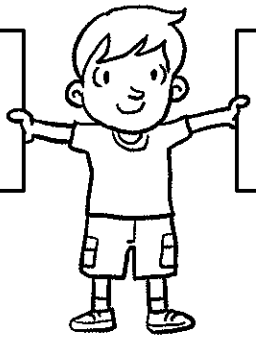	35	55

2

69	68	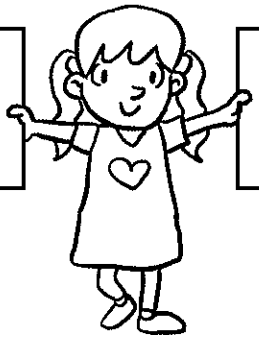	70	71	72

3

57	58	59	50	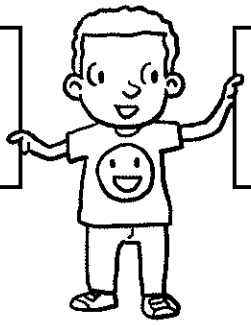	60

© 2012 Marshall Cavendish International (Singapore) Private Limited. Copying is permitted; see page ii.

Name: _____

Lesson 6 Numbers 80 to 100

Color.

1

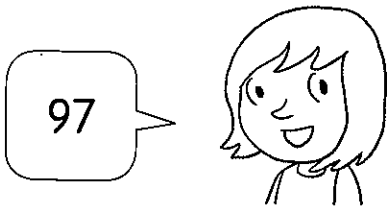

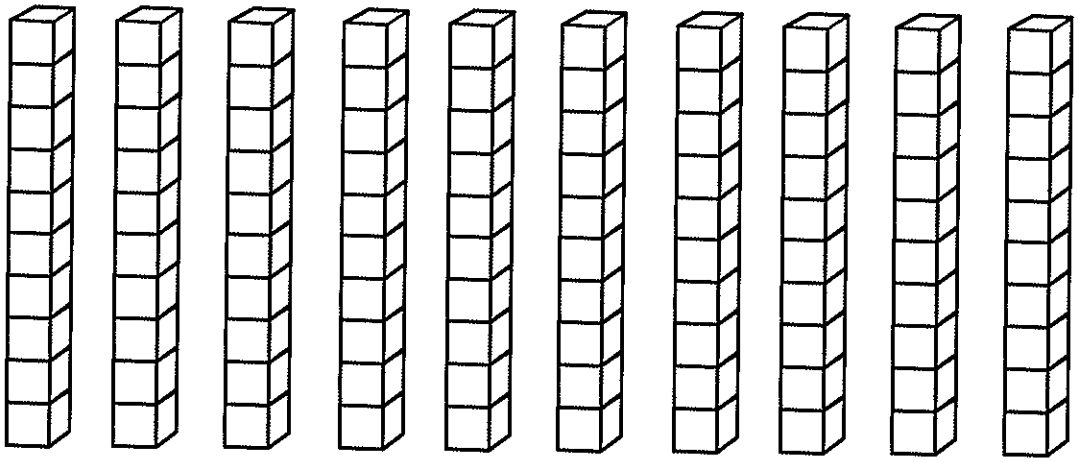

2

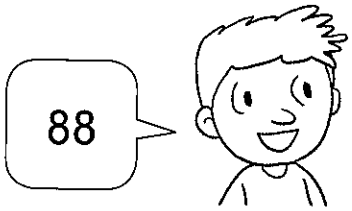

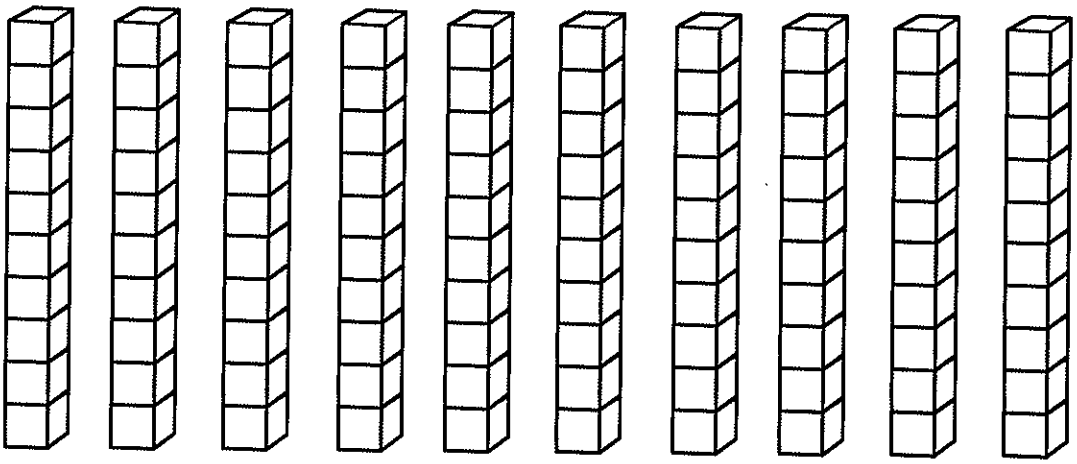

© 2012 Marshall Cavendish International (Singapore) Private Limited. Copying is permitted; see page ii.

Name: _____

What comes in between? Put a ✔.

1

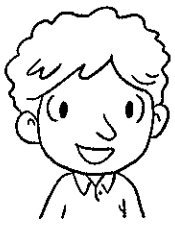

83 and 85

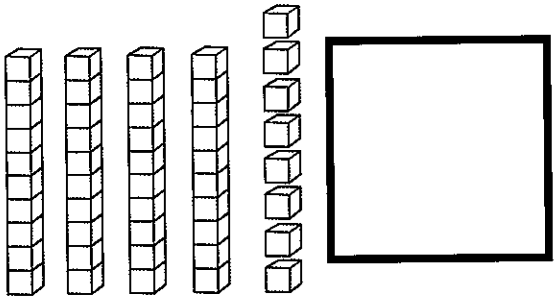

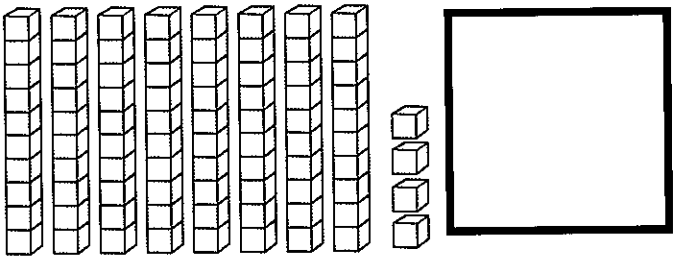

2

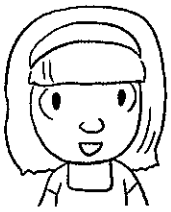

89 and 91

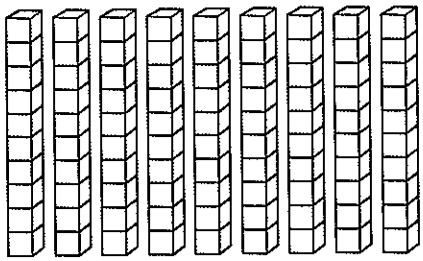

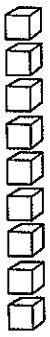

© 2012 Marshall Cavendish International (Singapore) Private Limited. Copying is permitted; see page ii.

Name: _____

What are the missing numbers from 88 to 92? Color.

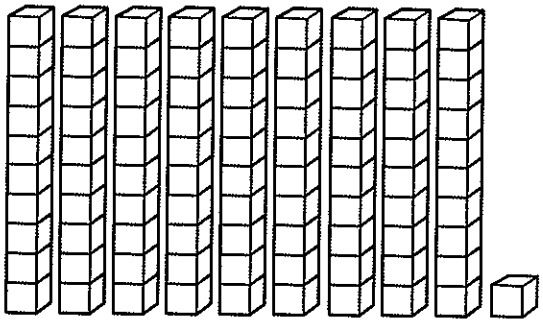

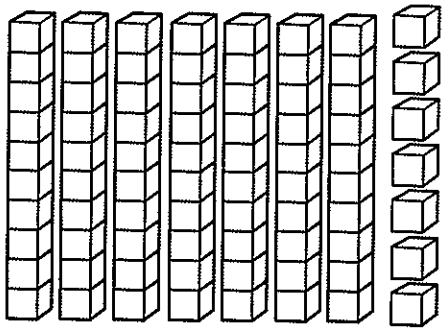

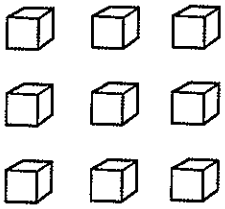

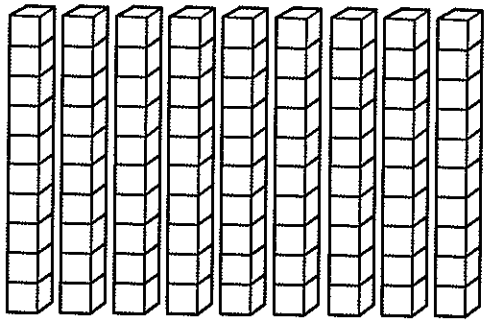

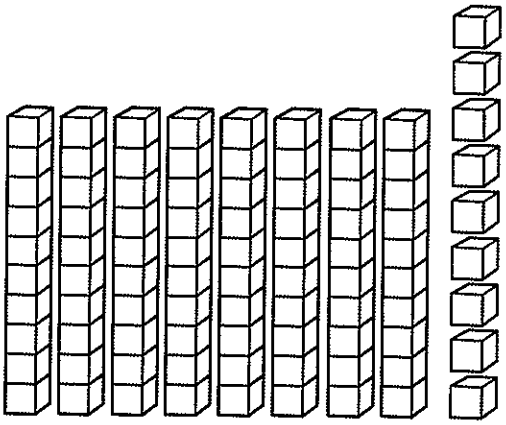

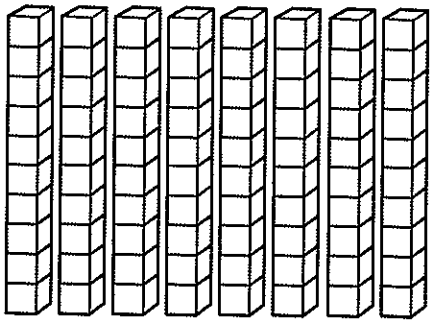

© 2012 Marshall Cavendish International (Singapore) Private Limited. Copying is permitted; see page ii.

Name: _____

Lesson 7 Numbers 1 to 100

Use a 100 Chart. Color the missing number.

1. 21, 31, [32 / 41], 51, 61

2. 47, [37 / 57], 67, 77, 87

3. 73, 74, 75, 76, [77 / 86]

4. 17, 18, 19, [20 / 29], 21

5. [9 / 20], 19, 29, 39, 49

6. 35, [36 / 45], 55, 65, 75

© 2012 Marshall Cavendish International (Singapore) Private Limited. Copying is permitted; see page ii.

Name: _____

Use a 100 Chart. Put a ✔ if true.

1

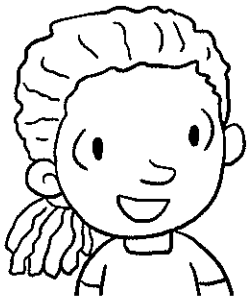

51 is after 50.

2

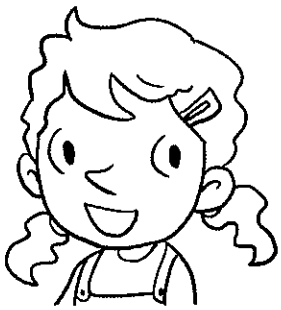

89 is before 88.

3

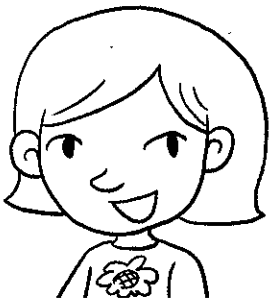

12 is after 22.

4

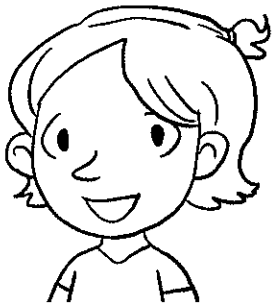

70 is in between 69 and 61.

© 2012 Marshall Cavendish International (Singapore) Private Limited. Copying is permitted; see page ii.